Strictly Confidential: (For Internal and Restricted use only)
Senior School Certificate Examination-2020
Marking Scheme – BIOLOGY (SUBJECT CODE - 044)
(PAPER CODE – 57/3/1,2,3)

General Instructions: -

1. You are aware that evaluation is the most important process in the actual and correct assessment of the candidates. A small mistake in evaluation may lead to serious problems which may affect the future of the candidates, education system and teaching profession. To avoid mistakes, it is requested that before starting evaluation, you must read and understand the spot evaluation guidelines carefully.**Evaluation is a 10-12 days mission for all of us. Hence, it is necessary that you put in your best efforts in this process.**
2. Evaluation is to be done as per instructions provided in the Marking Scheme. It should not be done according to one's own interpretation or any other consideration. Marking Scheme should be strictly adhered to and religiously followed. **However, while evaluating, answers which are based on latest information or knowledge and/or are innovative, they may be assessed for their correctness otherwise and marks be awarded to them.**
3. The Head-Examiner must go through the first five answer books evaluated by each evaluator on the first day, to ensure that evaluation has been carried out as per the instructions given in the Marking Scheme. The remaining answer books meant for evaluation shall be given only after ensuring that there is no significant variation in the marking of individual evaluators.
4. Evaluators will mark(√) wherever answer is correct. For wrong answer 'X"be marked. Evaluators will not put right kind of mark while evaluating which gives an impression that answer is correct and no marks are awarded. **This is most common mistake which evaluators are committing.**
5. If a question has parts, please award marks on the right-hand side for each part. Marks awarded for different parts of the question should then be totaled up and written in the left-hand margin and encircled. This may be followed strictly.
6. If a question does not have any parts, marks must be awarded in the left-hand margin and encircled. This may also be followed strictly.
7. If a student has attempted an extra question, answer of the question deserving more marks should be retained and the other answer scored out.
8. No marks to be deducted for the cumulative effect of an error. It should be penalized only once.
9. A full scale of marks 0-70 has to be used. Please do not hesitate to award full marks if the answer deserves it.
10. Every examiner has to necessarily do evaluation work for full working hours i.e. 8 hours every day and evaluate 20 answer books per day in main subjects and 25 answer books per day in other subjects (Details are given in Spot Guidelines).
11. Ensure that you do not make the following common types of errors committed by the Examiner in the past:-
    - Leaving answer or part thereof unassessed in an answer book.
    - Giving more marks for an answer than assigned to it.
    - Wrong totaling of marks awarded on a reply.

- Wrong transfer of marks from the inside pages of the answer book to the title page.
- Wrong question wise totaling on the title page.
- Wrong totaling of marks of the two columns on the title page.
- Wrong grand total.
- Marks in words and figures not tallying.
- Wrong transfer of marks from the answer book to online award list.
- Answers marked as correct, but marks not awarded. (Ensure that the right tick mark is correctly and clearly indicated. It should merely be a line. Same is with the X for incorrect answer.)
- Half or a part of answer marked correct and the rest as wrong, but no marks awarded.

12. While evaluating the answer books if the answer is found to be totally incorrect, it should be marked as cross (X) and awarded zero (0)Marks.

13. Any unassessed portion, non-carrying over of marks to the title page, or totaling error detected by the candidate shall damage the prestige of all the personnel engaged in the evaluation work as also of the Board. Hence, in order to uphold the prestige of all concerned, it is again reiterated that the instructions be followed meticulously and judiciously.

14. The Examiners should acquaint themselves with the guidelines given in the Guidelines for spot Evaluation before starting the actual evaluation.

15. Every Examiner shall also ensure that all the answers are evaluated, marks carried over to the title page, correctly totaled and written in figures and words.

16. The Board permits candidates to obtain photocopy of the Answer Book on request in an RTI application and also separately as a part of the re-evaluation process on payment of the processing charges

SECTION A

Note : Choose the correct option from the choices given in each of the following questions :

1 Introduction of an alien DNA into a plant host cell is achieved by making them

(A) Competent with bivalent ions

(B) Using microinjections

(C) Using gene gun

(D) Using lysozymes and chitinase

Ans. C / Using gene gun =1

[1 Mark]

2. One of the ex situ conservation methods for endangered species is

(A) Biosphere reserves

(B) National parks

(C) Cryopreservation

(D) Wildlife sanctuaries

Ans. C / Cryopreservation = 1

[1 Mark]

OR

Ozone gas is continuously formed in the stratosphere by

(A) Action of UV rays on nascent oxygen

(B) Reaction of oxygen with water vapour

(C) Action of UV rays on molecular oxygen

(D) Action of UV rays on water vapour

Ans. C / Action of UV rays on molecular oxygen = 1

[1 Mark]

3. Intense lactation in mothers acts as a natural contraceptive due to the

(A) Suppression of gonadotropins

(B) Hypersecretion of gonadotropins

(C) Suppression of gametic transport

(D) Suppression of fertilization

Ans. A / Suppression of gonadotropins = 1

[1 Mark]

4. The principle of vaccination is based on the property of

(A) Specificity

(B) Diversity

(C) Memory

(D) Discrimination between 'self' and 'non-self'

Ans. C / Memory =1 [1 Mark]

OR

Opioids act as

(A) Depressants

(B) Pain killers

(C) Euphoria providers

(D) Stimulants

Ans. A / Depressants =1 [1 Mark]

5. Nematode specific genes were introduced into the tobacco host plant by using the vector

(A) Plasmid

(B) Bacteriophage

(C) pBR 322

(D) *Agrobacterium*

Ans. D / *Agrobacterium* = 1 [1 Mark]

SECTION B

6. *Spirulina* is a rich source of proteins. Mention the two ways by which large scale culturing of these microbes is possible.

Ans. Grown in waste water from potato processing plants (starch rich) /straw / molasses / animal manure/ sewage (any two) // bioreactor, using any two above mentioned materials = 1+1

[2 Marks]

7. How does EcoRI specifically act on DNA molecule ? Explain.

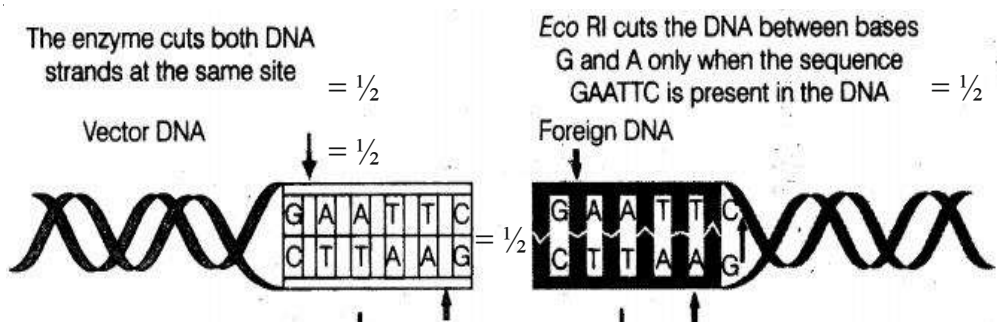

Ans. Inspects the length of a DNA sequence, finds its specific recognition sequence as $\frac{5'GAATTC\ 3'}{3'CTTAAG\ 5'}$, binds to the DNA, and cut each of the two strands of the double helix at specific points in their sugar-phosphate backbones = ½ × 4

//

[2Marks]

8. (a) Explain the cause responsible in a human to have sex chromosomes as 'XXY' instead of 'XX' or 'XY'.

(b) List any two ways such individuals are different from the normal being.

Ans. a) Failure of segregation of chromatids during cell division cycle/ nondisjunction/ aneuploidy, resulting in gain of an extra X chromosome in a male after fertization

= ½ × 2

b) Development of breasts/ gynaecomastia , sterile individuals = ½ × 2

[2Marks]

9. Name and explain the technique that can be used in developing improved crop varieties in plants bearing female flowers only.

Ans. Artificial hybridization = ½

The female flower buds are bagged before the flower open, when stigma becomes receptive pollination is carried out using the desired pollen , and flower is rebagged (and fruits are allowed to develop) = ½ × 3

[2Marks]

OR

When are the non-flowering plants said to be homothallic and monoecious; and heterothallic and dioecious ? Give an example of each.

Ans. Homothallic and monoecious : bisexual condition / having both male and female reproductive structures on the same plant, eg. *Chara* and several fungi or any other suitable example = ½ × 2

Heterothallic and dioecious: unisexual condition / having either male or female reproductive structures present in different plants, example *Marchantia* or any other suitable example = ½ × 2

[2Marks]

10. Mention the kind of interaction mycorrhizae exhibit. How is Glomus in mycorrhizal association beneficial to the plants ?

Ans. Symbiotic relationship / mutualism = ½

absorbs phosphorus from the soil, provides resistance to the root borne pathogens, tolerance to salinity and drought, overall increase in the plant growth (any three)= ½× 3

[2Marks]

11. Given below is the segment of a DNA strand. Write its complementary strand and the RNA strand that can be transcribed from the DNAmolecule formed.

5' TAC CGT GAC GTC 3'

Ans. Complementary strand 3' ATG GCA CTG CAG 5' (correct polarity) = ½ (correct sequence) = ½

RNA strand 5' UAC CGU GAC GUC 3' (correct polarity) = ½ (correct sequence) = ½

[1+ 1 = 2Marks]

12. Name the type of Ecological Pyramid that can exist as upright as well as inverted. Explain how does it happen.

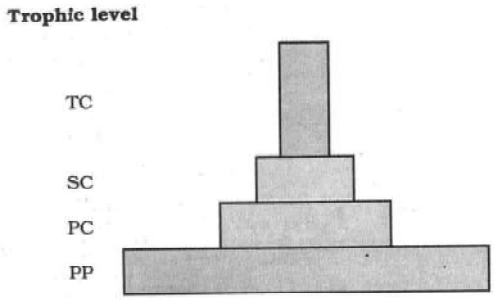

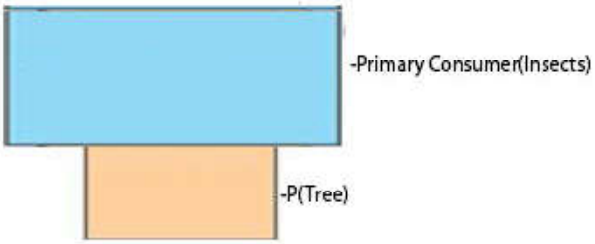

Ans. Pyramid of number = ½

Pyramid of number

A. Upright Pyramid B. Inverted Pyramid

=½×2

Grassland Ecosystem Tree Ecosystem (both example) = ½

/ /

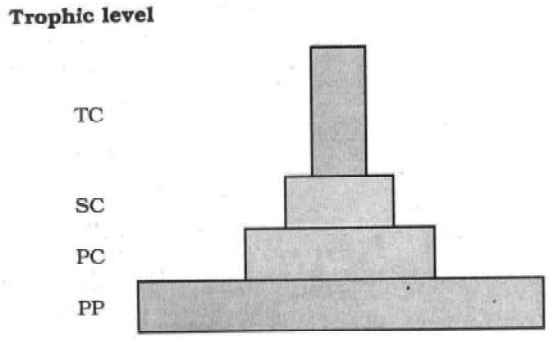

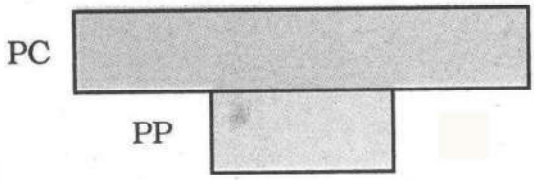

Pyramid of Biomass = ½

A. Upright Pyramid B. Inverted Pyramid

= ½ × 2

Tree Ecosystem

Sea Ecosystem (both example) = ½

//

In the upright pyramid of number the producers / grass are more than the number of primary consumer / secondary consumer = ½

Eg. grassland ecosystem = ½

In inverted pyramid of number the producer is less in number than the number of primary consumer = ½

Eg. Tree and insects feeding on it = ½

//

In the upright pyramid of biomass the producers / tree are more in biomass than the primary consumer / secondary consumer = ½

Eg. forest ecosystem = ½

In inverted pyramid of biomass the biomass of the producer/phytoplanktons are less than the biomass of the zooplanktons / small standing crop of phytoplanktons supports large standing crop of zooplanktons = ½

Eg. Pyramid of biomass in sea = ½

[2Marks]

SECTION C

13. "Cotton bollworms enjoy feeding on cotton plants, but get killed when feed on Bt cotton plant." Justify the statement.

Ans. Once a bollworm feeds on Bt cotton plant the inactive protoxin produced by *Bacillus thuringiensis*, is converted into an active form of toxin, due to the alkaline pH of the gut which solubilise the crystals, the activated toxin binds to the surface of its midgut epithelial cells, create pores that cause cell swelling and lysis, and eventually cause death of the insect = ½ × 6

[3 Marks]

OR

(a) Mention the cause of ADA deficiency in humans.

(b) How is gene therapy carried out to treat the patients suffering from this disease ?

(c) State the possibility of a permanent cure of this disease.

Ans. a) Caused due to the deletion of the gene for adenosine deaminase = ½

b) lymphocytes from the blood of the patient are grown in a culture medium outside the body, a functional ADA cDNA (using a retroviral vector) is then introduced into theselymphocytes which are subsequently returned to the patient, patient requires periodic infusion of such genetically engineered lymphocytes = ½ × 3

c) if the gene isolated from bone marrow cells producing ADA, is introduced into cells at early embryonic stages it could be a permanent cure = ½ + ½

[3 Marks]

14. (a) Differentiate between Intrauterine insemination and Intrauterine transfer.

(b) Mention one positive and one negative application of amniocentesis.

Ans. a) IUI - the semen collected either from the husband or a healthy donor is artificially introduced either into the vagina or into the uterus of the female = 1

IUT - embryos with more than 8 blastomeres transferred into the uterus = 1

b) Positive application: used to test for the presence of certain genetic disorders / Down's syndrome / Klinefelter's syndrome / Haemophilia / Sickle-cell anemia = ½

Negative application : used to detect sex of the foetus and leads to female foeticides = ½

[3 Marks]

15. Explain the solutions found by Ahmed Khan, a Bengaluru based plastic sack manu facturer, after realising the problems created by plastic wastes.

Ans. Polyblend a fine powder was made from recycled modified plastic , this was mixed with the bitumen to lay roads which proved to enhance the bitumen's water repellant properties , and helped to increase road life by the factor of three = 1 × 3

[3 Marks]

16. Mention the chemical nature of an antibody and name the type of cells they are produced by. Write the difference between active and passive immune responses on the basis of antibodies.

Ans. Made up of proteins / peptide , B-lymphocytes / B-cells = ½ + ½

Active immunity - due to exposure to antigens / pathogens / vaccination / immunisation leads to production of antibodies by the individual, slow process = ½ + ½

Passive immunity - Ready-made antibodies are directly given to protect the body of an individual against foreign agents, fast process/ provide immediate immunity = ½ + ½

[3 Marks]

OR

Name the cells that act as HIV factory in humans when infected by HIV. Explain the events that occur in these infected cells.

Ans. Macrophages = ½

Once the virus enters the human body the virus / viral genome infects macrophages where its RNA genome replicates , to form viral DNA , with the help of the enzyme reverse transcriptase, this viral DNA gets incorporated into host cell's DNA , and directs the infected cells to produce virus particles = ½ × 5

[3 Marks]

17. (a) Why is the collection of white winged moths and dark winged moths made in England between 1850 – 1920 considered a good example of natural selection ?

(b) "Evolution is based on chance events in nature and chance mutations in organ isms." Justify the statement.

Ans. a) During Pre-industrialisation white-winged moths survived due to white coloured lichens on trees, During post-industrialisation white-winged moths did not survive due to predation / predators could spot the moth against contrasting back ground, then the dark-winged or melanised moths survived, this showed that in a mixed population of white and dark winged moths those who can adapt better will survive =½ × 4

b) excess use of herbicides /pesticides and antibiotics has resulted in selection of resistant varieties that developed due to chance mutation (in much lesser time scale) = 1

[2 +1 = 3 Marks]

18. (a) Compare the mechanism of sex determination in humans with that of honey bees, with respect to chromosome number.

(b) How is the gamete formation comparable in the above two cases ?

Ans. a) In honeybee union of a sperm and an egg develops as a female (queen or worker), and an unfertilised egg develops as a male (drone) by means of parthenogenesis, the females are diploid / having 32 chromosomes and males are haploid / having 16 chromosomes , in humans- both male and female individuals have 23 pair of chromosomes / diploid / female 44+ XX and males 44+ XY =½ × 4

b) In humans gametes are formed by meiosis, in honeybee female gametes are formed by meiosis and male gametes by mitosis =½ × 2

[2 +1 = 3 Marks]

19. Differentiate between the pattern of inheritance in humans of the blood diseases, haemophilia and thalassemia.

Ans.

	Haemophilia		Thalassemia
1.	Sex linked recessive disorder	1.	Autosomal recessive disorder
2.	heterozygous female carrier may transmit it both to her son and daughter	2	Transmitted from both the carrier parents
3.	males are generally affected but female are rarely affected	3.	both sexes can be affected

(both corresponding points to be written for credit) = 1 × 3

[3 Marks]

20. Identify i, ii, iii, iv, v and vi in the following table :

No.	Organism	Bioactive molecules	Use
1	*Monascus purpureus*	i	ii
2	iii	iv	Antibiotic
3	v	Cyclosporin A	v

Ans. i) statin

ii) cholesterol lowering agent

iii) *Penicillium notatum*

iv) Penicillin

v) *Trichoderma polysporum*

iv) Immunosuppressive agent = ½ × 6

[3 Marks]

21. (a) Write the scientific name of methanogen bacteria. Where are these bacteria generally found ? Explain their role in biogas production.

(b) Name the components of biogas.

Ans. a) *Methanobacterium* =½

found in the anaerobic sludge / rumen of cattle , they grow anaerobically on cellulosic material and cause its breakdown (into methane CO_2 and H_2) = ½ × 2

b) methane , CO_2 , H_2 = ½ × 3

[1½+1 ½= 3 Marks]

SECTION -D

22.

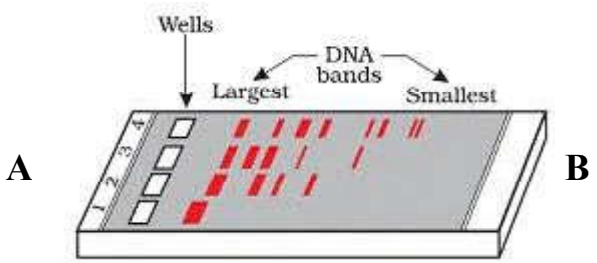

Given below is the diagram representing the observations made for separating DNA fragments by Gel electrophoresis technique. Observe the illustration and answer the questions that follow :

(a) Why are the DNA fragments seen to be moving in the direction A → B ?

(b) Write the medium used on which DNA fragments separate.

(c) Mention how the separated DNA fragments can be visualised for further technical use.

Ans. a) Because the DNA fragments are negatively charged =1

b) Agarose gel =1

c) After staining DNA with ethidium bromide, followed by exposure to UV rays =½ × 2

[3 Marks]

23.

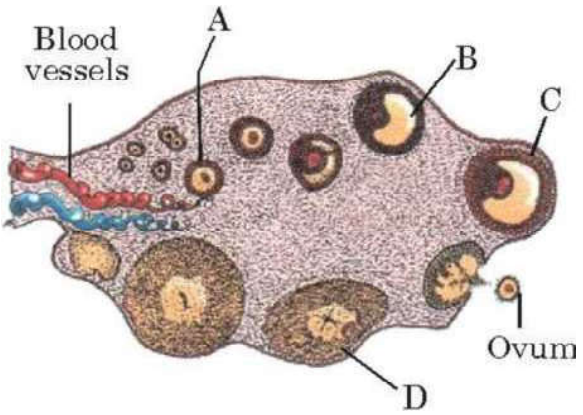

Study the transverse section of human ovary given below and answer the questions that follow :

(a) Name the hormone that helps in the growth of A → B → C.

(b) Name the hormone secreted by A and B.

(c) State the role of the hormone produced by D.

Ans. a) Gonadotropins // FSH and LH = 1

b) Estrogen =1

c) Maintenance of uterine endometrium =1

[3 Marks]

24.

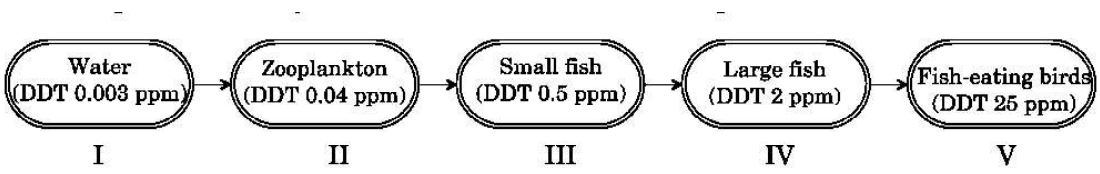

Indiscriminate use of chemicals, pesticides and weedicides by humans are polluting our water bodies, which in turn are harming the living organisms. Study the flow chart and answer the questions based on it.

(a) Why does the concentration of DDT seem to be considerably highin the top consumer ?

(b) How would the organisms at the highest level be affected ?

(c) Name the phenomenon observed.

Ans. a) DDT cannot be metabolised or excreted so gets accumulated by an organism , increase in concentration at successive trophic levels =½ × 2

b) Disturb calcium metabolism in fish eating birds / causes thinning of egg shell , premature breaking of eggs leading to population decline =½ × 2

c) Biomagnification =1 [3 Marks]

SECTION - E

25. (a) According to ecologists, tropical regions in the world account for greater biological diversity. Justify.

(b) Why are habitat loss and alien species invasion considered as the causes of biodiversity loss ? Explain with the help of an example of each.

Ans. a) (i) have remained relatively undisturbed for millions of years / had a long evolutionary time for species diversification =1

(ii) environment less seasonal / more constant and predictable / such constant environment promotes niche specialization =1

(iii) more solar energy available in the tropics contributes to higher productivity and greater diversity =1

b) <u>Habitat loss</u>

Amazon rain forest is being cut for cultivating soyabeans / degradation of habitat by pollution / human activities leading to clearing of forests for commercial or tourism purpose =1 (any other relevant example)

<u>Alien species invasion -</u>

The Nile perch introduced into Lake Victoria in East Africa led eventually to the extinction of an ecologically unique assemblage of more than 200 species of cichlid fish in the lake / Recent illegal introduction of the African catfish *Clarias gariepinus* for aquaculture purposes is posing a threat to the indigenous catfishes in our rivers / carrot grass / lantana / water hyacinth causes threat to our indigenous species =1

(any other relevant example)

[5 Marks]

OR

(a) What is an ecological succession ?

(b) Differentiate between primary and secondary succession. Why is secondary succession faster than primary succession ? Explain with suitable examples.

(c) What are pioneer species ? Give examples of pioneer species in Xerarch and Hydrarch successions respectively.

Ans. a) The gradual and fairly predictable change in the species composition of a given area is called ecological succession =1

b)

Primary succession	Secondary succession
Starts in an area where	Areas that somehow
no living organisms	lost all the living organisms
ever existed /	that existed there /
bare rock / newly created pond /	abandoned farmlands /
reservoir / bare area	flooded field area / burnt forest . =1

Secondary succession is faster since some soil or sediment is already present =1

eg. abondoned lands/ burnt or cut forests/ lands that have been flooded =½

c) The species that invade a bare area are called pioneer species = ½

Xerarch- lichens , Hydrarch- phytoplanktons =½ × 2

[5 Marks]

26. (a) Name the type of DNA that forms the basis of DNA fingerprinting and mention two features of this DNA.

(b) Write the steps carried out in the process of DNA fingerprinting technique, and mention its application.

Ans. a) Satellite DNA / repetitive DNA =½

These sequences normally do not code for any proteins, these sequence show high degree of polymorphism = ½ × 2

b) (i) isolation of DNA,

(ii) digestion of DNA by restriction endonucleases,

(iii) separation of DNA fragments by electrophoresis,

(iv) transferring (blotting) of separated DNA fragments to synthetic membranes such as nitrocellulose or nylon,

(v) hybridisation using labelled VNTR probe,

(vi) detection of hybridised DNA fragments by autoradiography =½ x 6

Application - Forensic science / determining population and genetic diversities / paternity test = ½

[5 Marks]

OR

Explain the role of different genes in a lac operon, when in a 'Switched On' state.

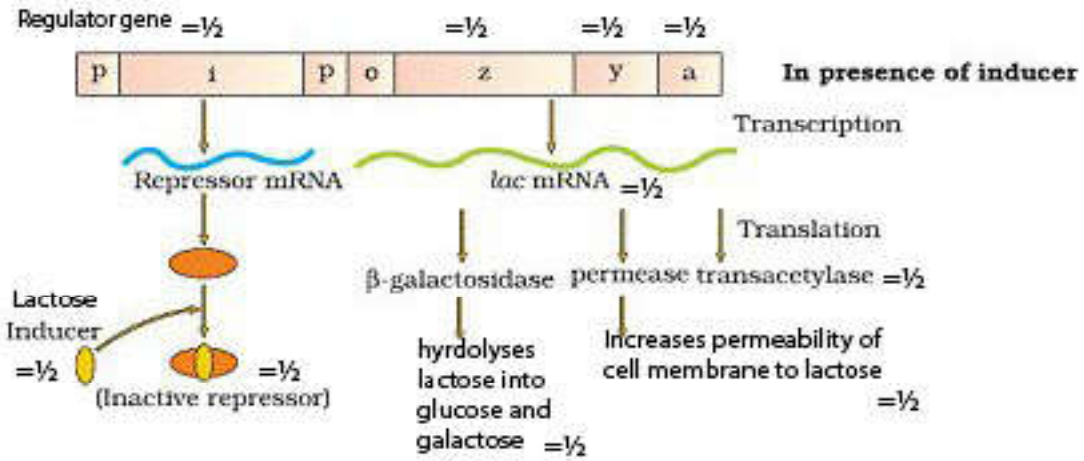

Ans. The regulator gene produces repressor, inactivated in the presence of inducer, that is lactose, RNA polymerase then gets access to the promoter gene and transcription proceeds =½ × 4

z gene codes for beta-galactosidase (ß-gal), responsible for the hydrolysis of the disaccharide lactose into galactose and glucose =½ × 2

y gene codes for permease , which increases permeability of the cell to ß-galactosides / lactose =½ × 2

a gene encodes enzyme transacetylase =1

//

[5 Marks]

27. (a) Draw a diagram of a fully developed embryo sac of an angiosperm. Label its chalazal end and any other five parts within the embryo sac.

(b) Why does the development of an endosperm precede that of the embryo in angiosperm ?

(c) Number of chromosomes in an onion plant cell is 16. Name the cells of the embryo sac having 16 and 24 chromosomes formed after fertilisation.

Ans. a)

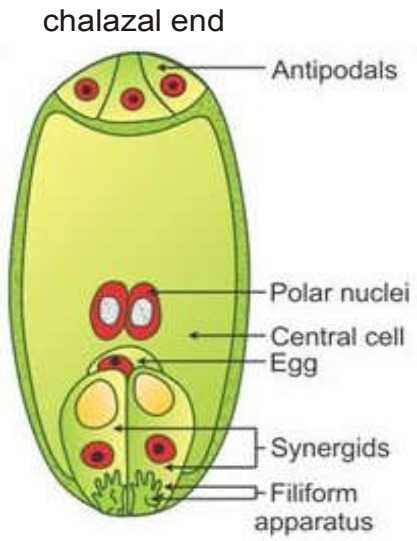

Mature Embryo Sac